Β.2.5

1.

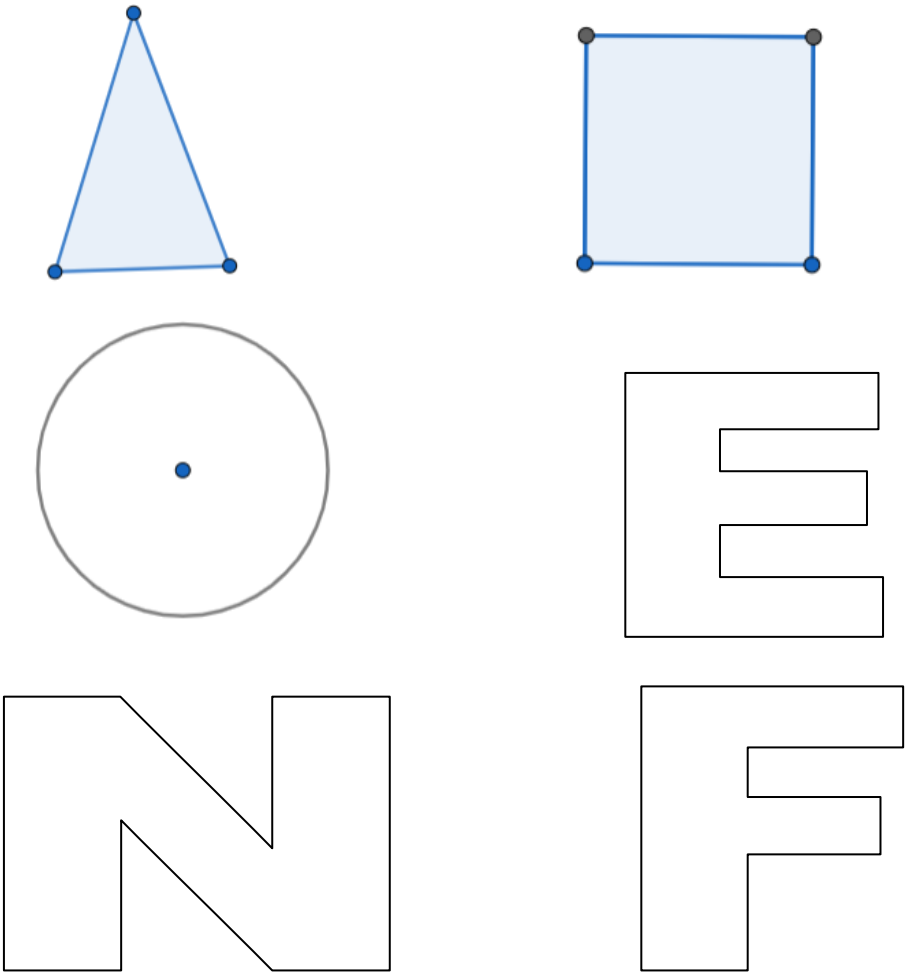

Να εξετάσεις αν τα παρακάτω σχήματα έχουν κέντρο συμμετρίας :

Β.2.4

1. *Να βρείτε το συμμετρικό του Α ως προς κέντρο συμμετρίας το Ο.*

I.

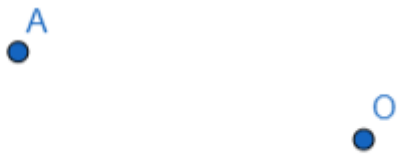

II.

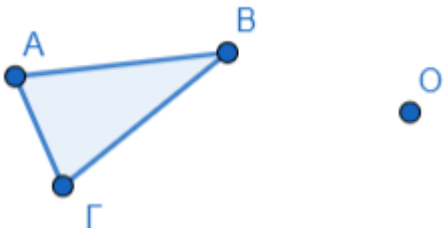

III.

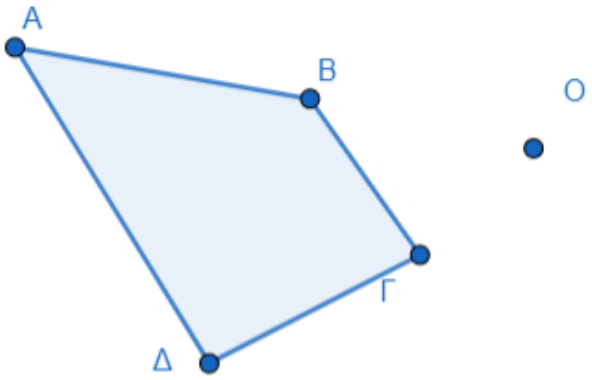

IV.

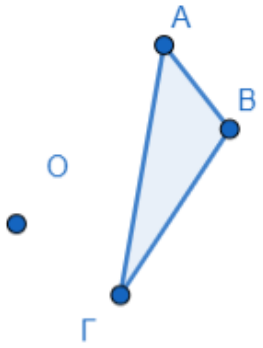

V.

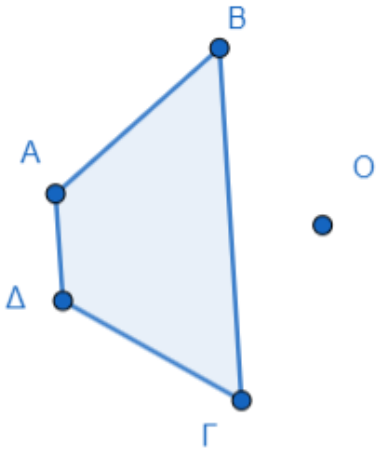

VI.

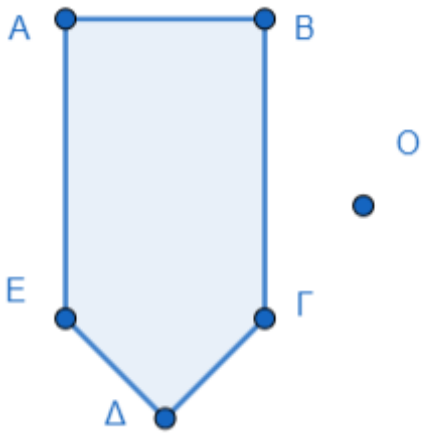