ΟΝΟΜΑ: _____

Μαθηματικά 2η Ενότητα

12. Σύγκριση αριθμών - Τα σύμβολα = , > , <

1. Γράφω τους αριθμούς και βάζω τα σύμβολα < , > , =

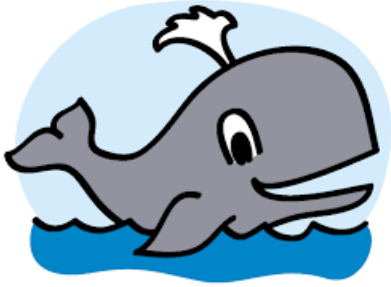

Θυμάμαι ότι το στόμα της φάλαινας τρώει πάντα τα πιο πολλά.

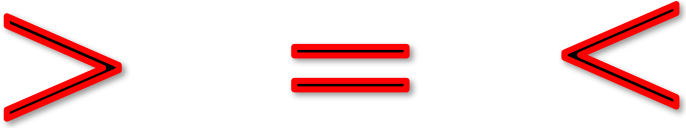

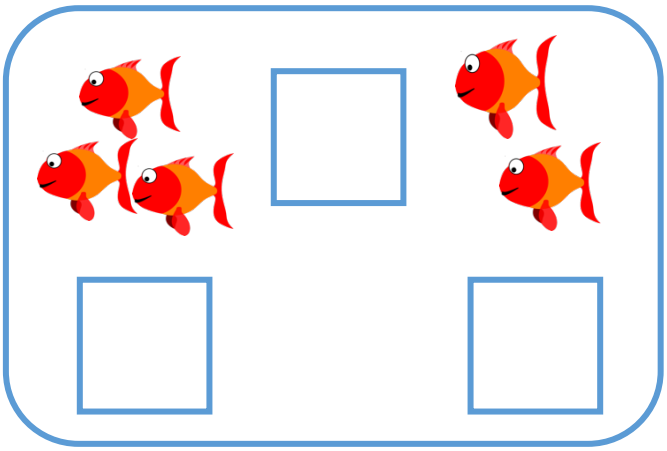

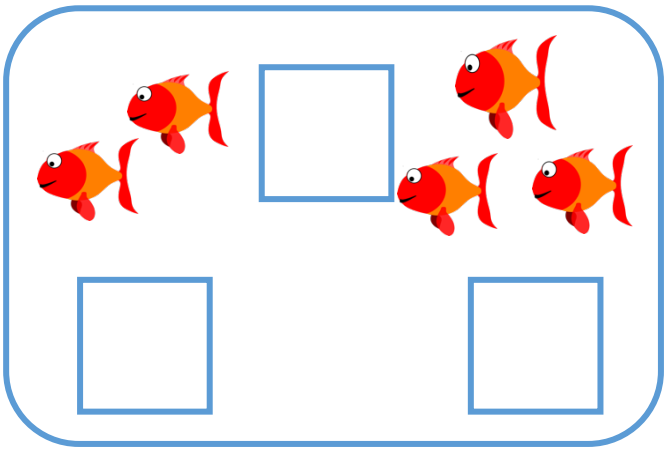

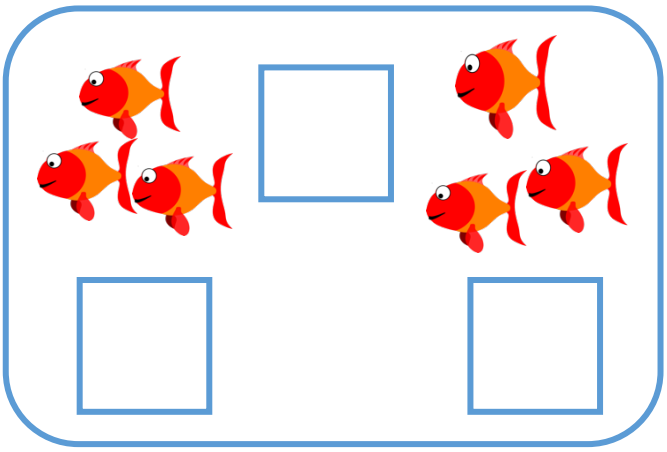

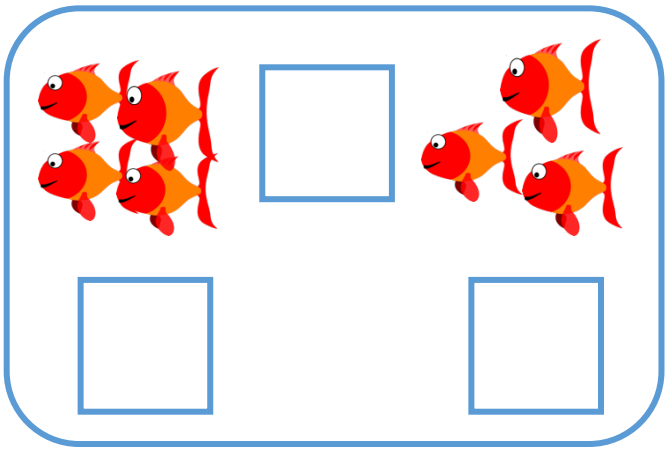

2. Βάζω το σωστό σύμβολο < , > , = .

4	☐	5	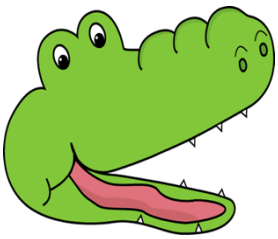	8	☐	7
9	☐	6		2	☐	6
5	☐	5	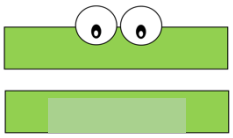	10	☐	5
1	☐	3	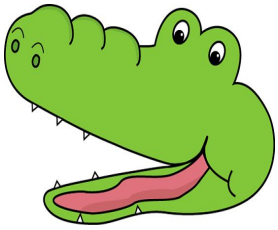	3	☐	0

3.

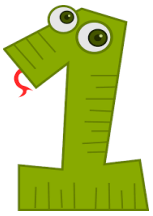

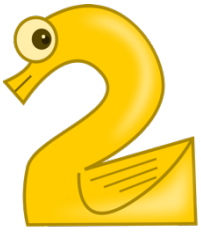

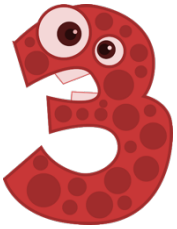

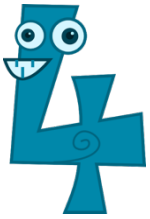

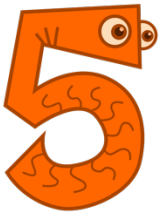

Γράφω κάτω από τους αριθμούς το **ονομά** τους.