Σχήματα 1ο Φύλλο εργασίας

Όνομα:_____

1.

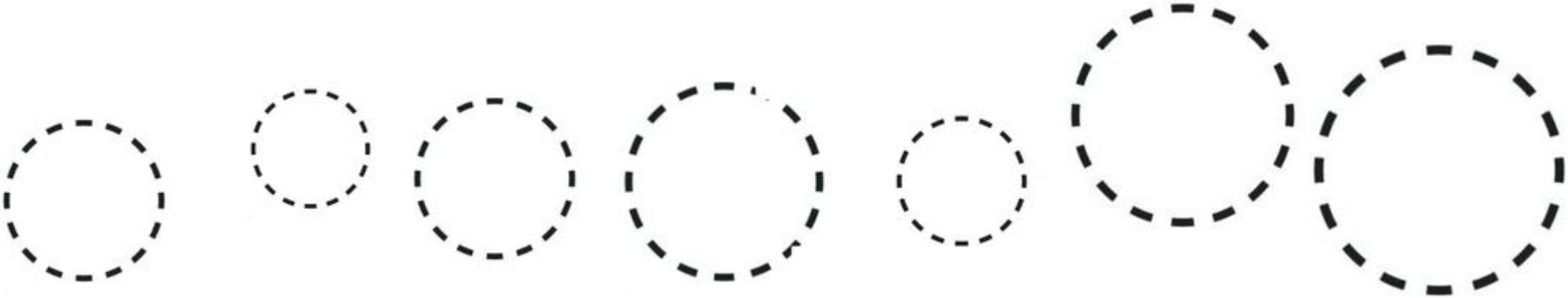

Μπορείς να ολοκληρώσεις τους κύκλους;

2.

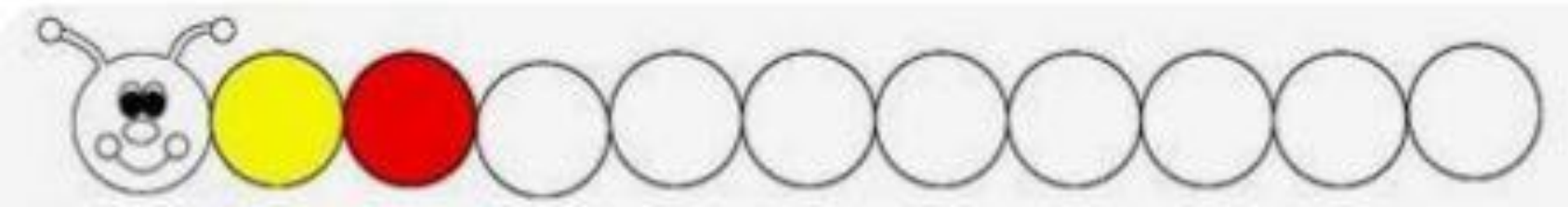

Μοτίβο κύκλων: Σκέψου και χρωμάτισε σωστά.

3.

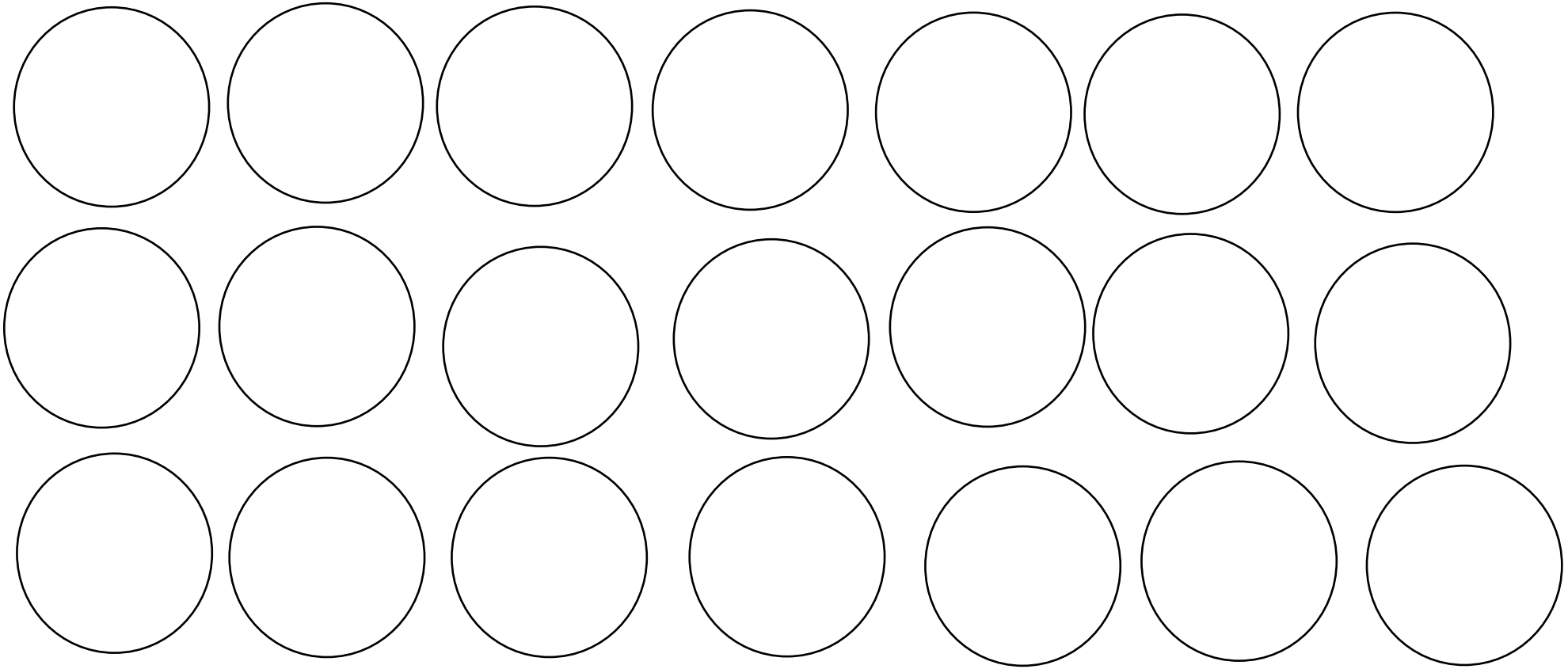

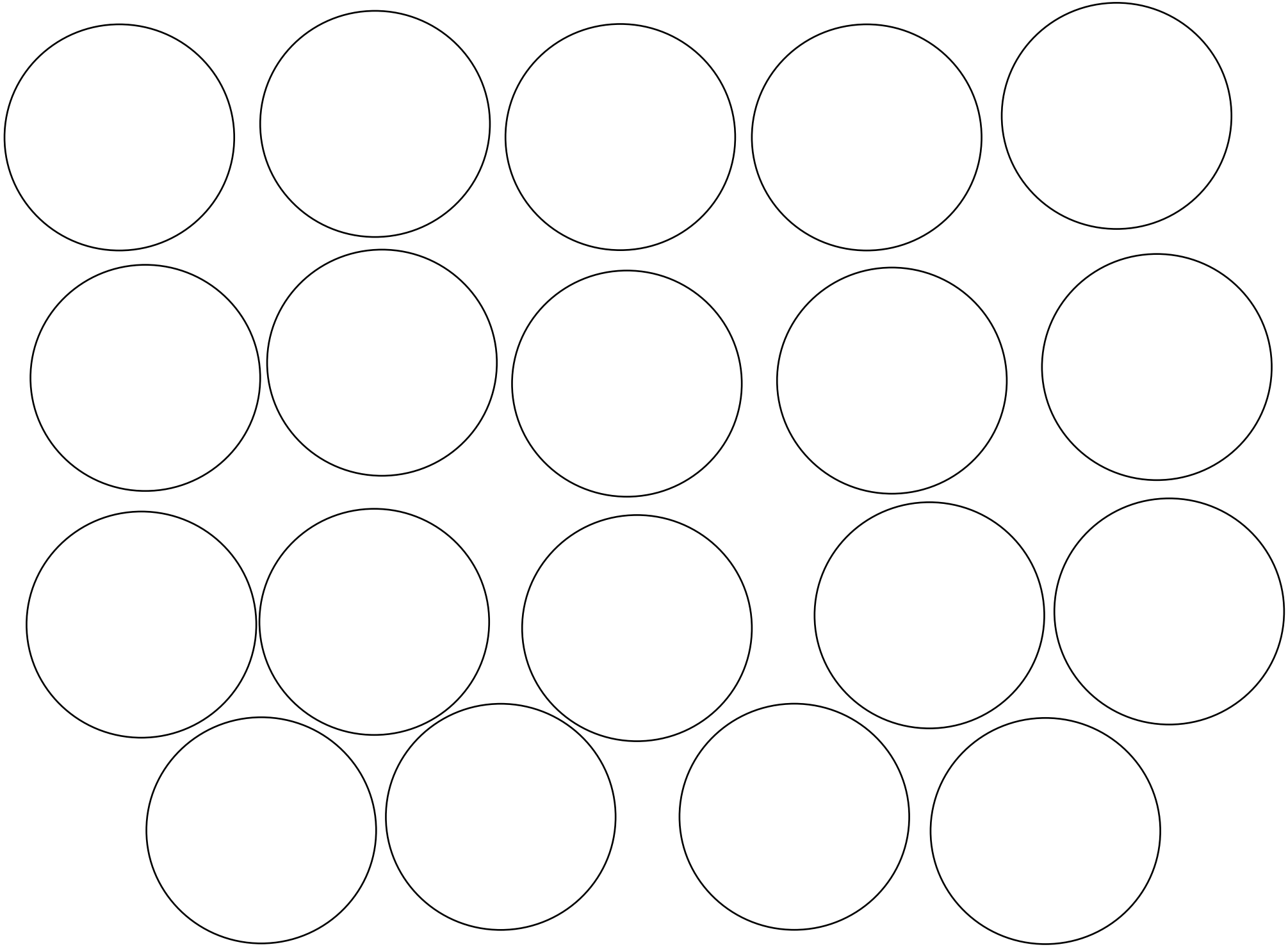

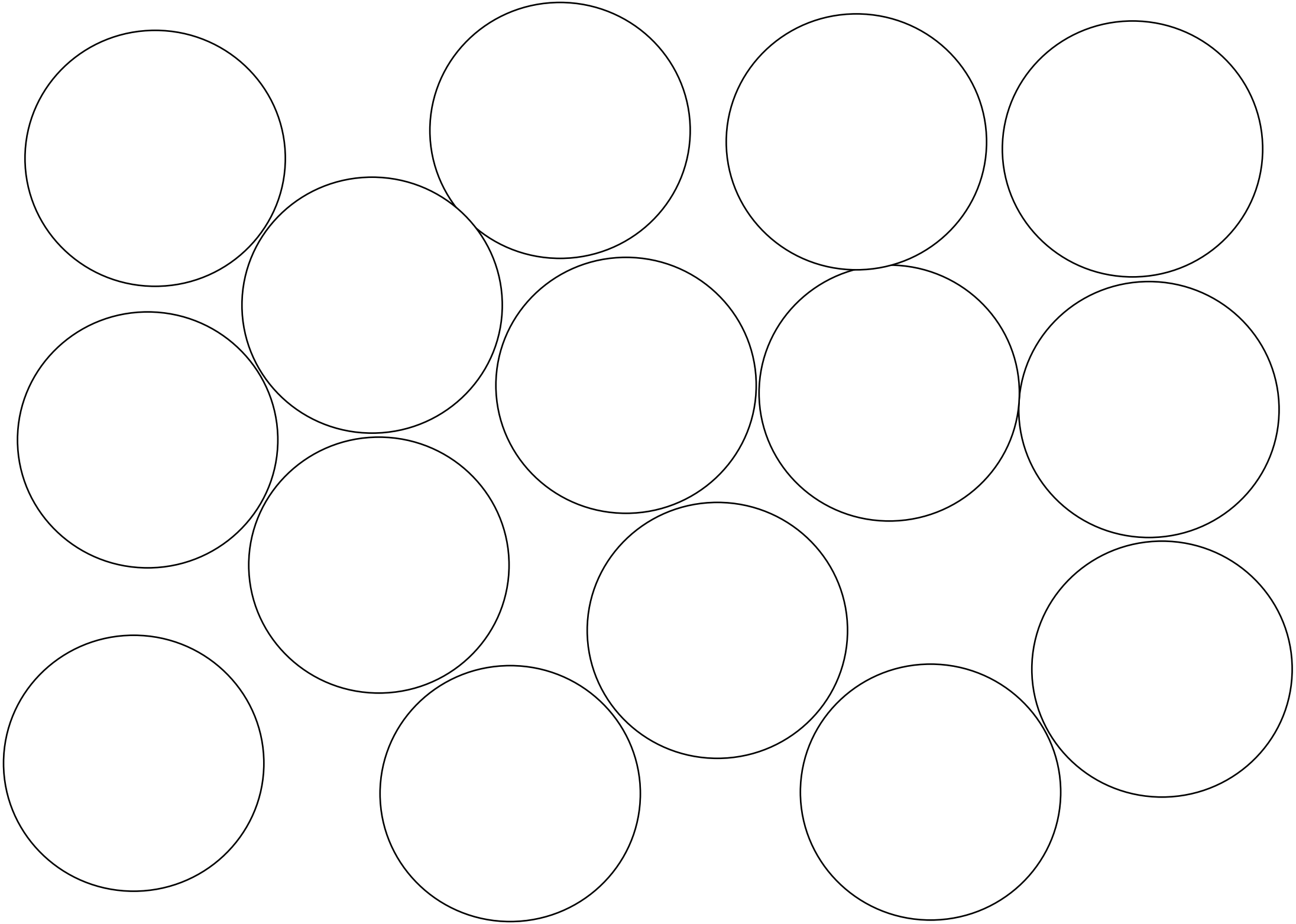

Κόψε 3 κύκλους και κόλλησέ τους από τον μικρότερο στον μεγαλύτερο

Μικρός	**Μεσαίος**	**Μεγάλος**

Σχήματα 2ο Φύλλο εργασίας

Όνομα:_____

1.

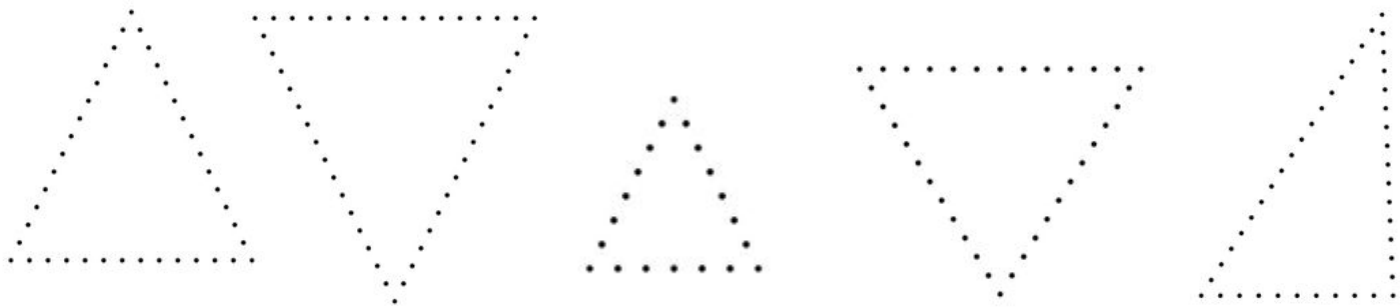

Μπορείς να ολοκληρώσεις τα τρίγωνα;

2.

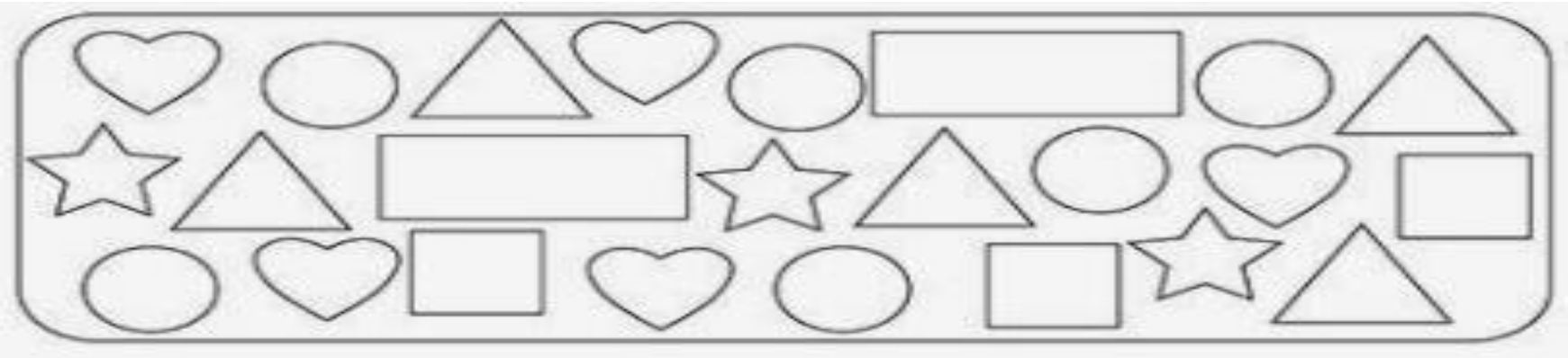

Βρες τα τρίγωνα και χρωμάτισέ τα με το χρώμα των βατόμουρων.

3.

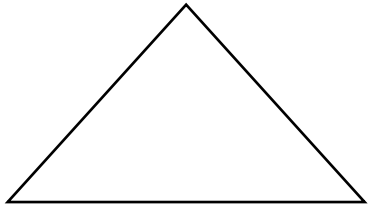

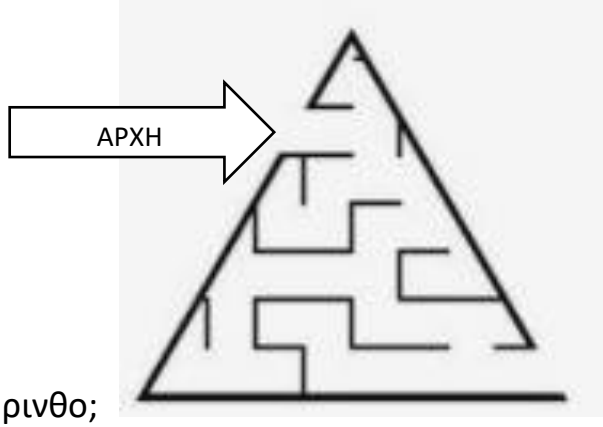

Πόσα τρίγωνα βρήκες;

4. Μπορείς να μπεις και να βγεις στο λαβύρινθο;

Σχήματα 3ο Φύλλο εργασίας

Όνομα:_____

1.

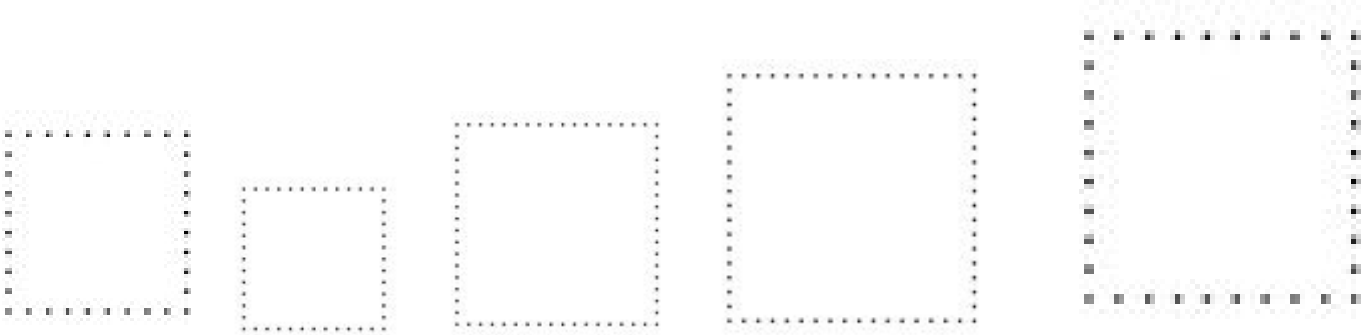

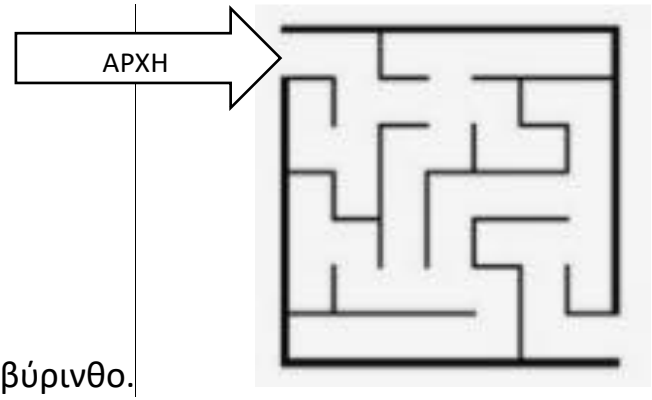

Μπορείς να ολοκληρώσεις τα τετράγωνα;

2. Λύσε το λαβύρινθο.

3.

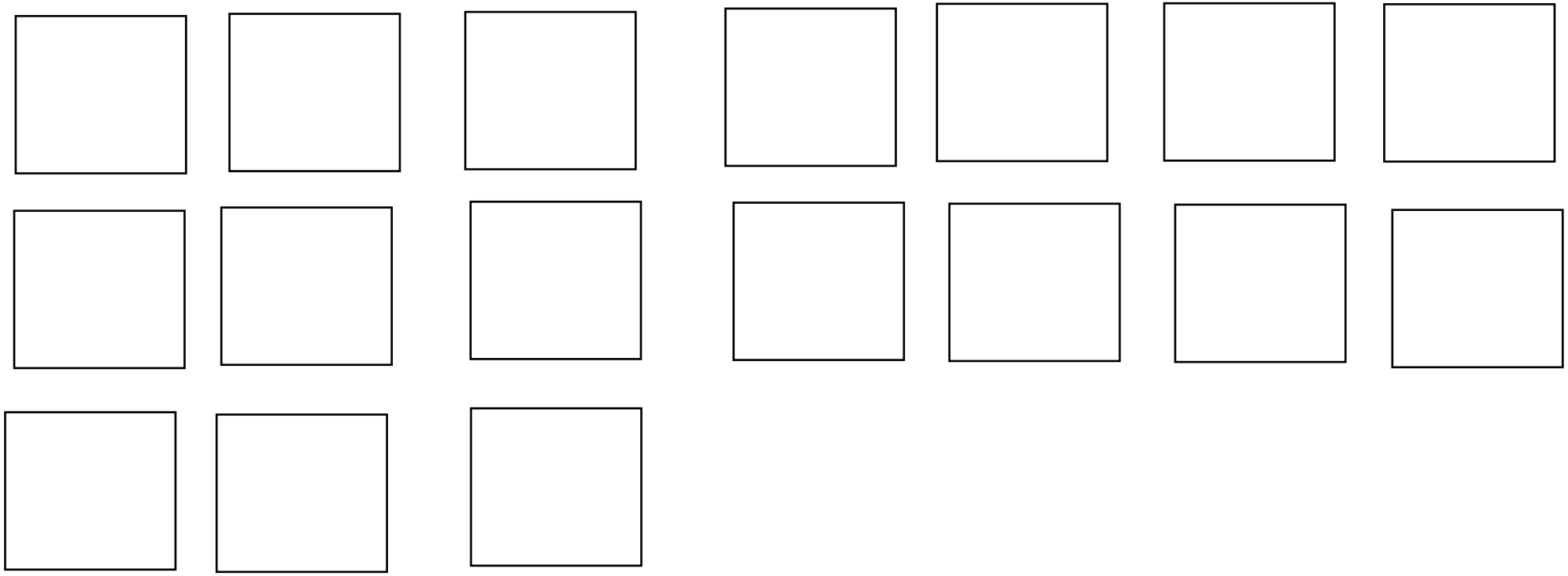

Βάλε τα τετράγωνα από το μεγαλύτερο στο μικρότερο

Μεγάλο	**Μεσαίο**	**Μικρό**

Σχήματα 4ο Φύλλο εργασίας

Όνομα:_____

1.

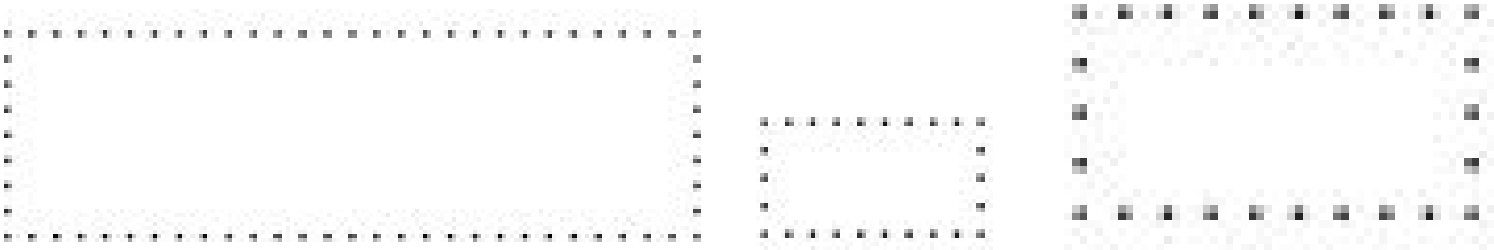

Μπορείς να ολοκληρώσεις τα ορθογώνια παραλληλόγραμμα;

2.

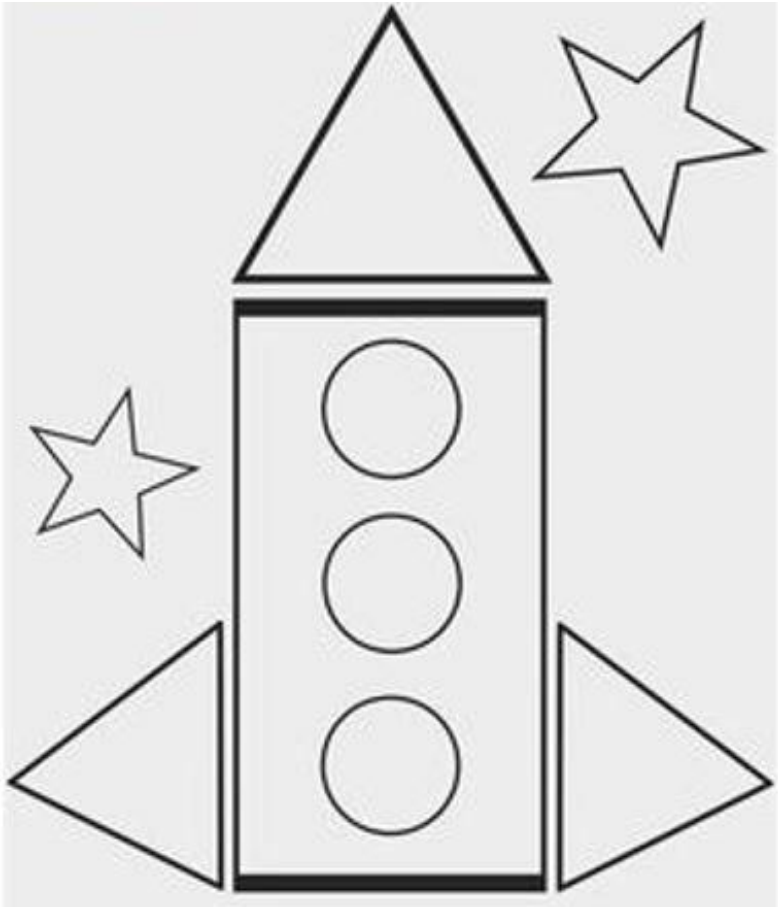

Μπορείς να χρωματίσεις ΜΟΝΟ το ορθογώνιο παραλληλόγραμμο;

3.

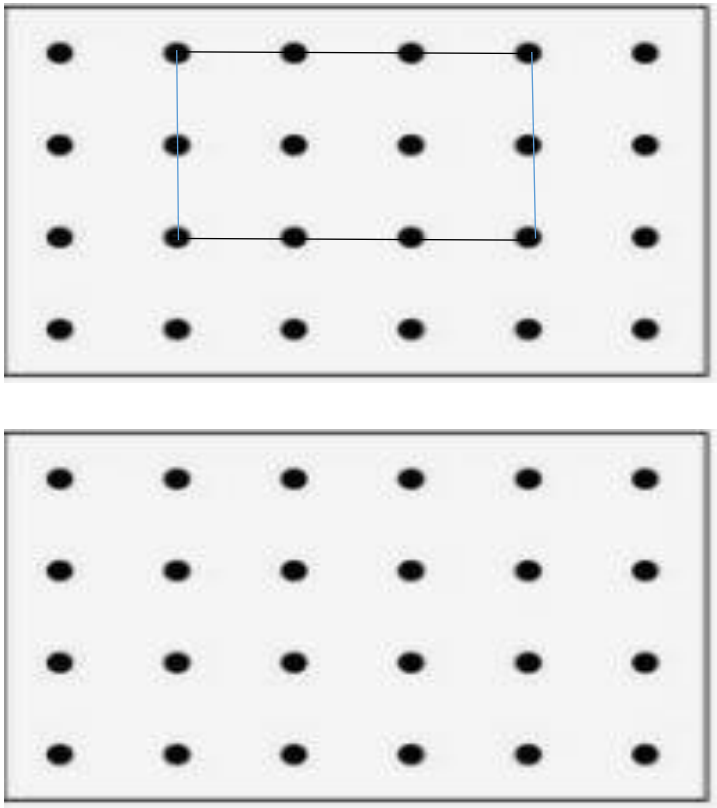

Μπορείς να ενώσεις τελίτσες και να φτιάξεις ένα ορθογώνιο παραλληλόγραμμο; Δες το δικό μου!

Σχήματα 5ο Φύλλο εργασίας

Όνομα:_____

1.

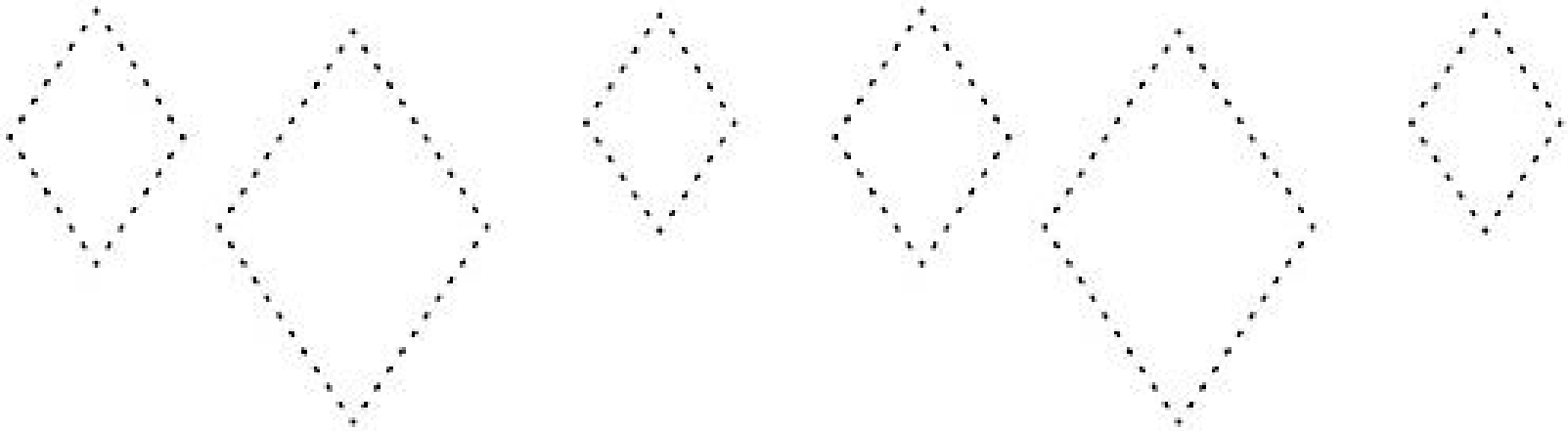

Μπορείς να ολοκληρώσεις τους ρόμβους;

2.

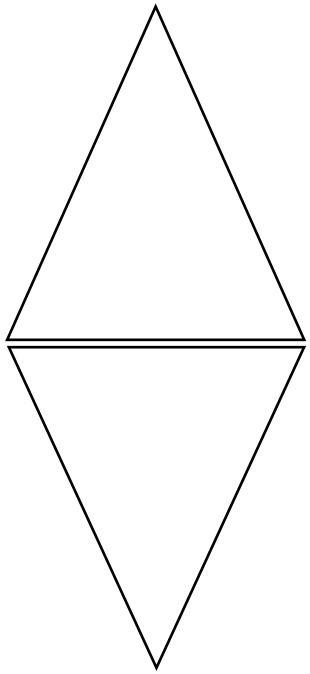

Κόψε 2 τρίγωνα και προσπάθησε να φτιάξεις ένα ρόμβο.

3.

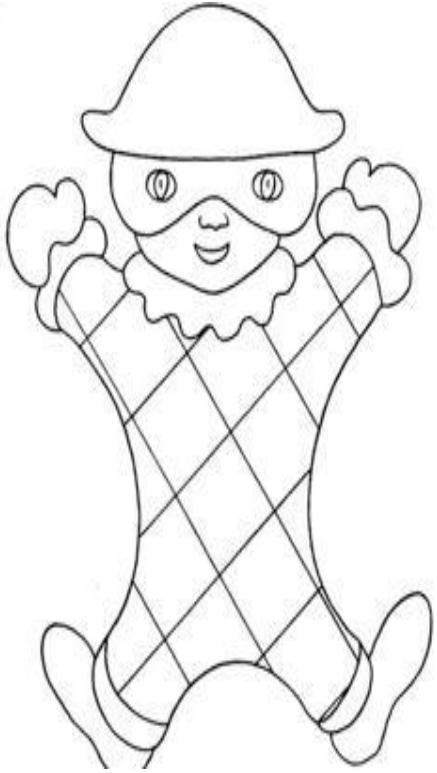

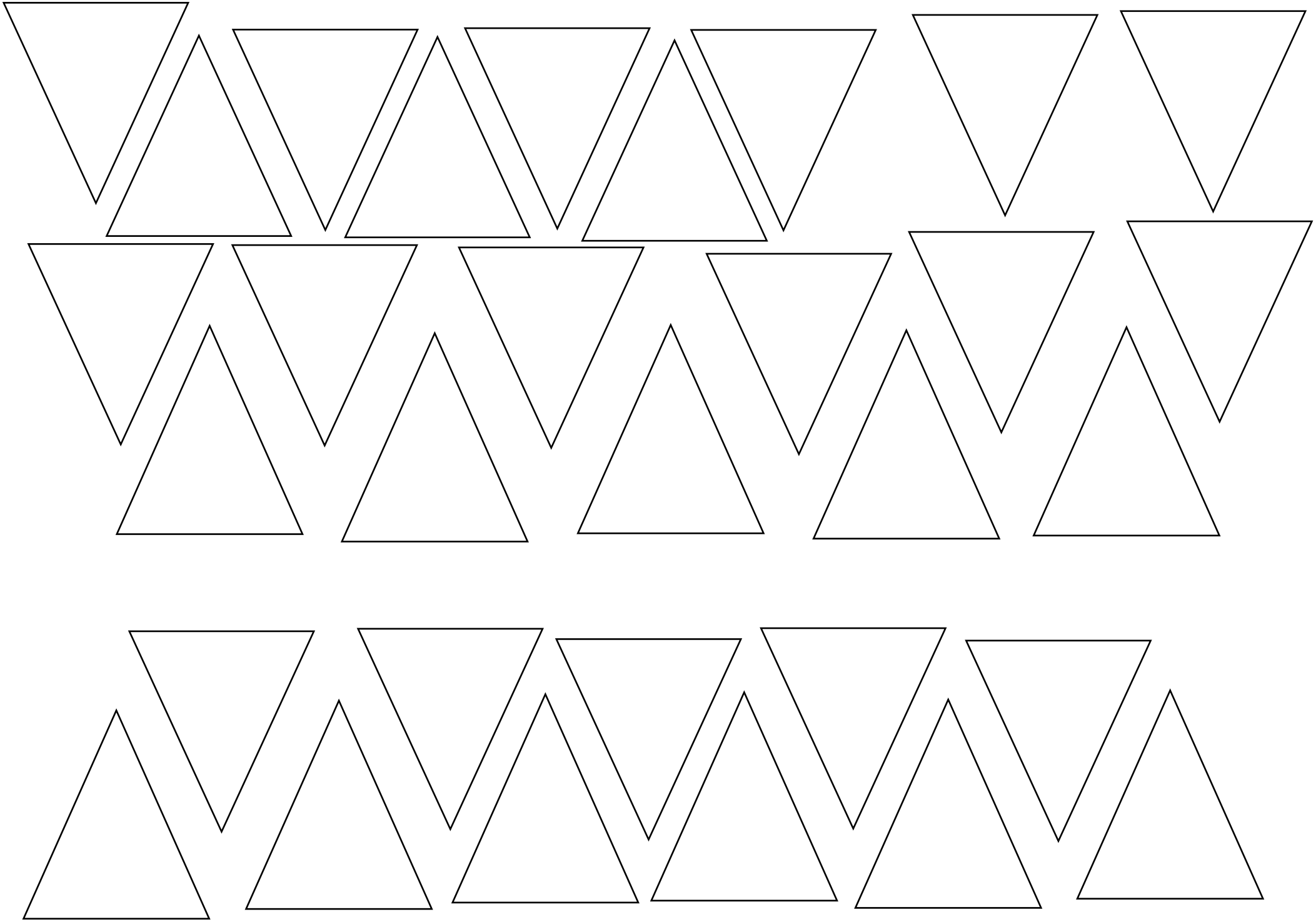

Χρωμάτισε τη στολή του Αρλεκίνου

Σχήματα 6ο Φύλλο εργασίας

Όνομα:_____

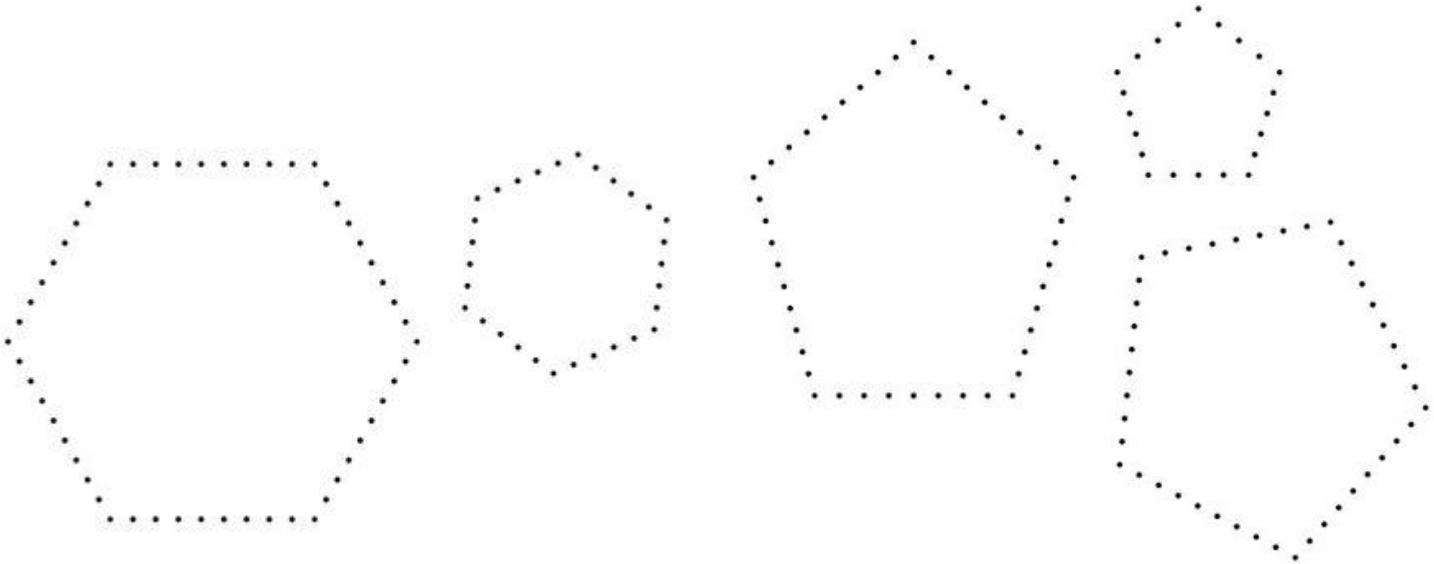

Φτιάξε τα ΠΟΛΥΓΩΝΑ